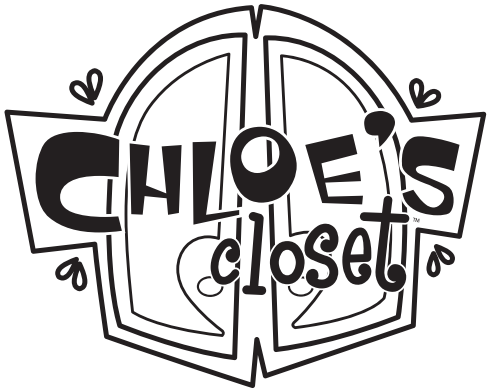

Because of lower gravity, a person who weighs 100kg on earth would only weigh 38kg on the surface of Mars.

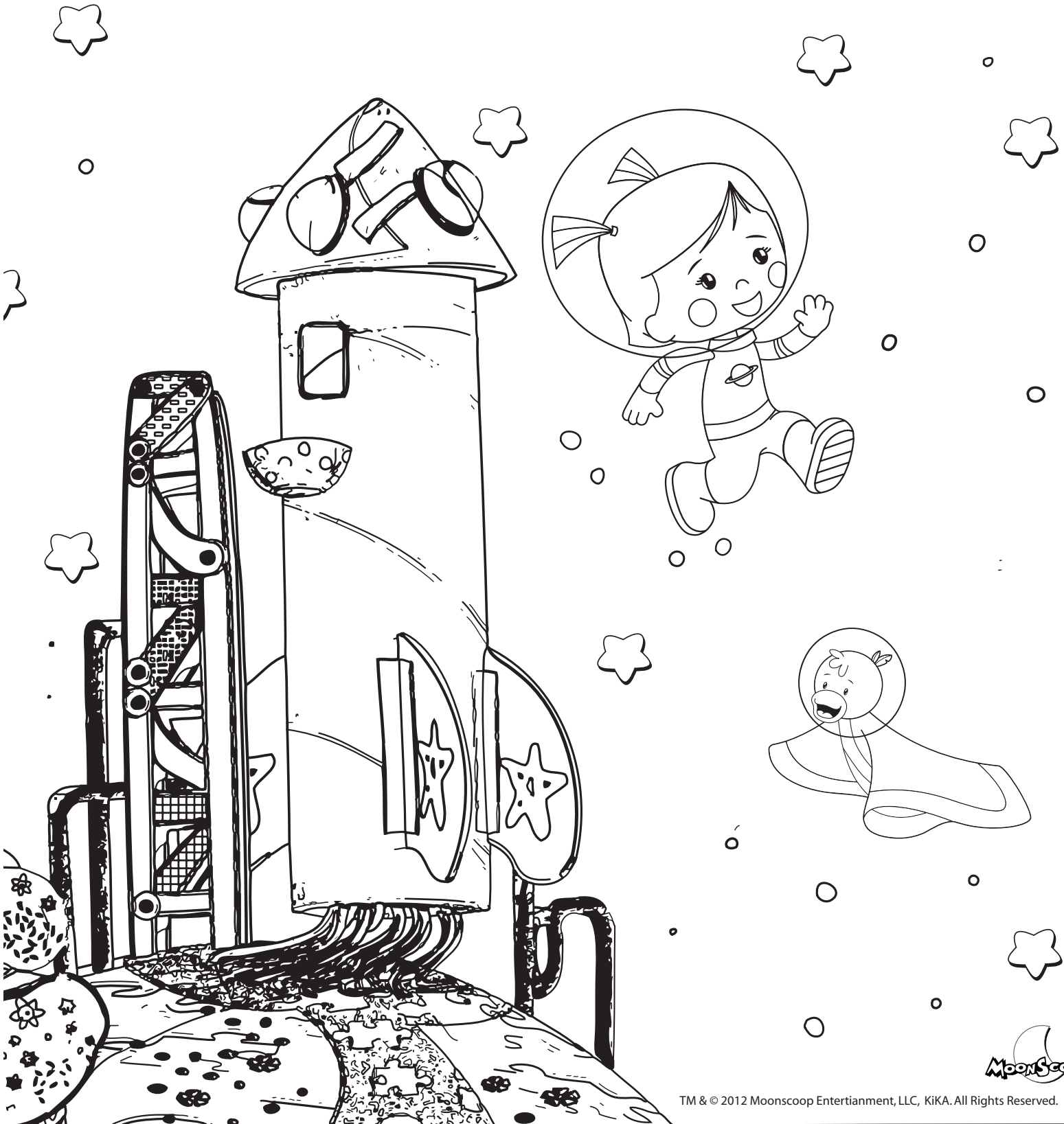

TM & © 2012 Moonscoop Entertianment, LLC, KiKA. All Rights Reserved.

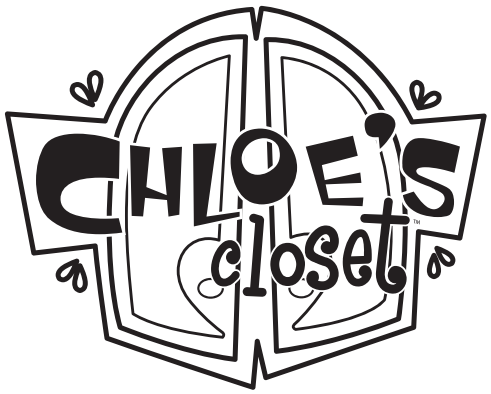

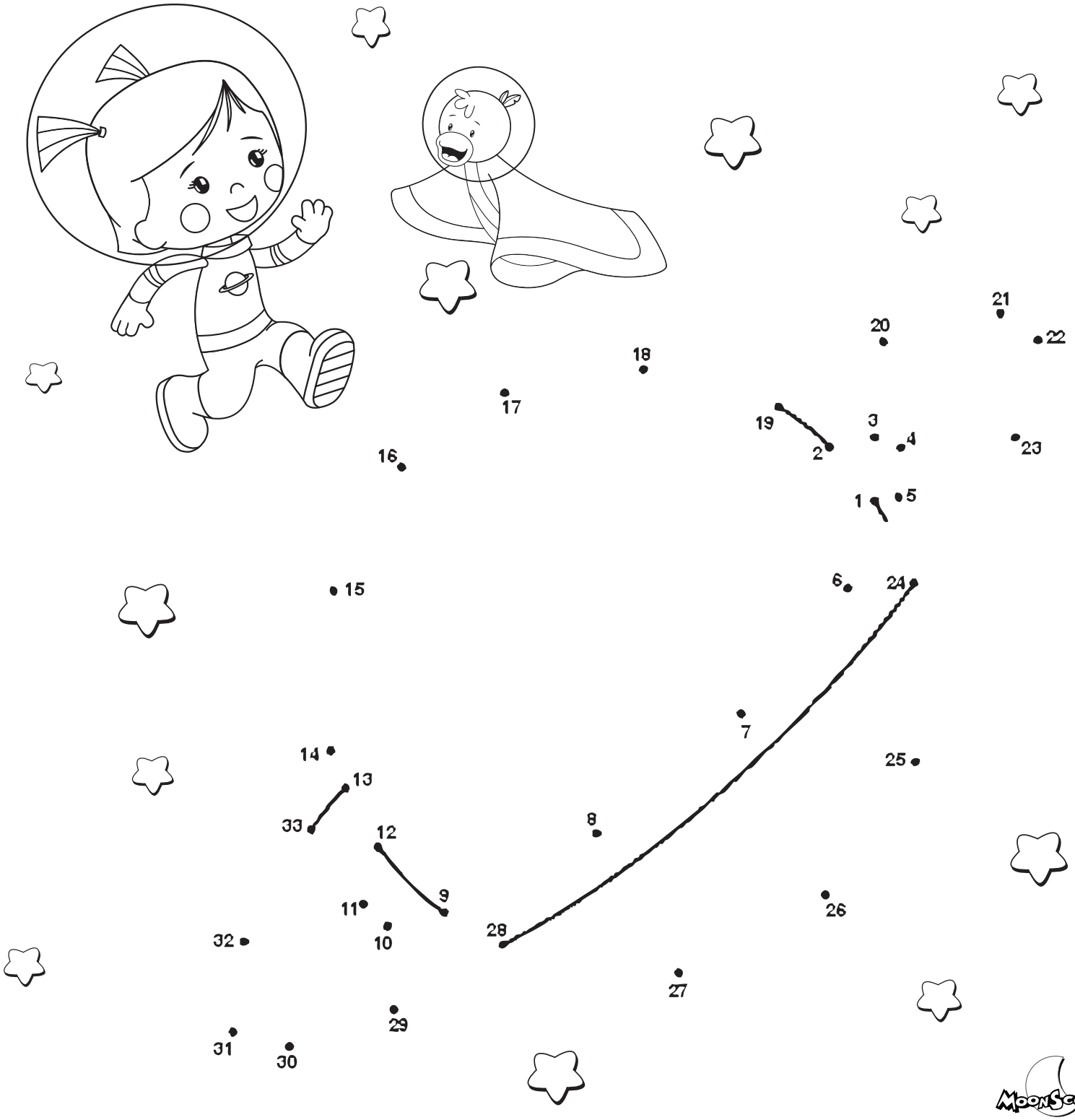

Connect the dots to see what planet Chloe and Lovely Carrott are visiting. Do you know this planets name?

ANSWER: Saturn

TM & © 2012 Moonscoop Entertianment, LLC, KiKA. All Rights Reserved.

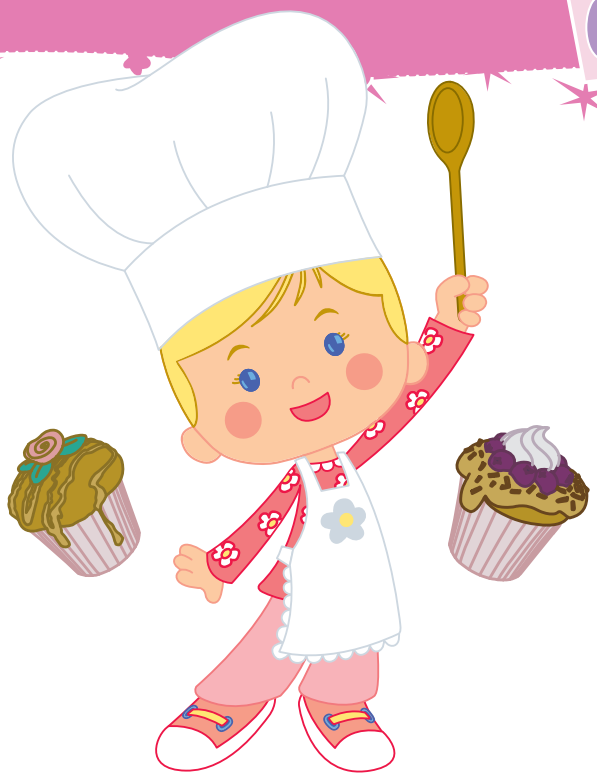

HELP BAKER CHLOE DECORATE THIS CUPCAKE

©2010 Mike Young Productions Ltd., KI.KA, ARD. All Rights Reserved.

CHLOE'S closet

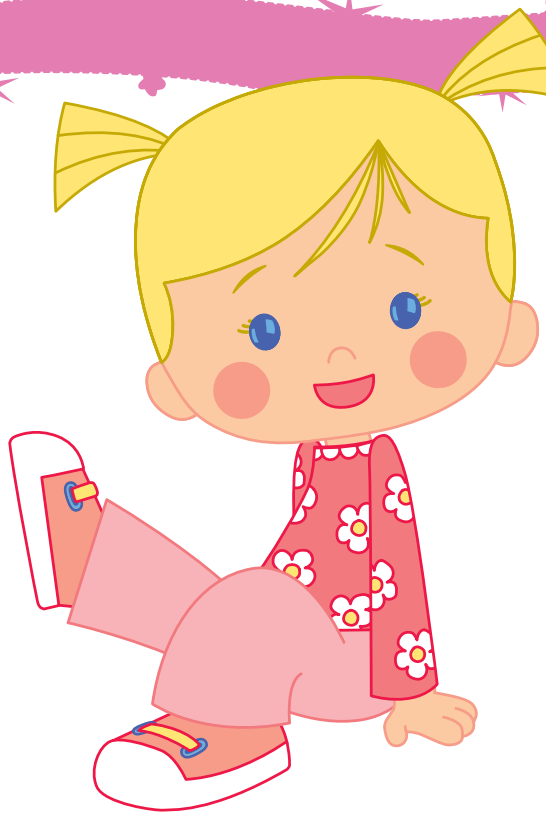

WHICH CHLOE BELOW IS THE REAL CHLOE?

1

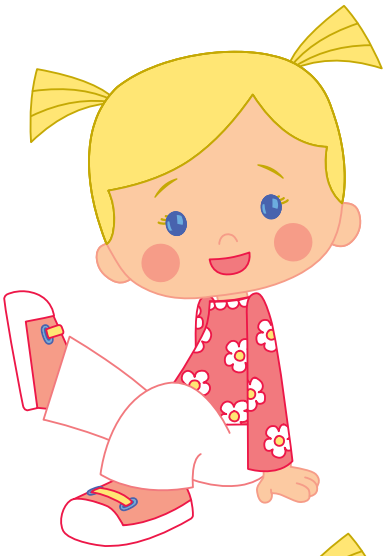

2

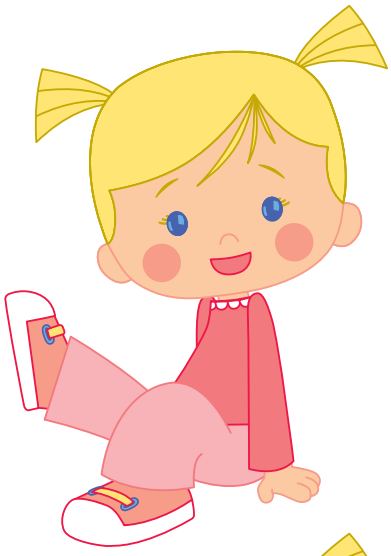

3

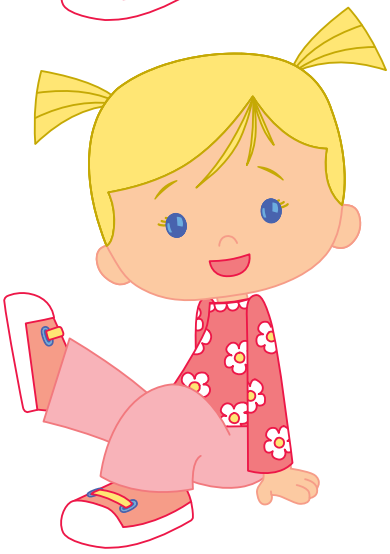

4

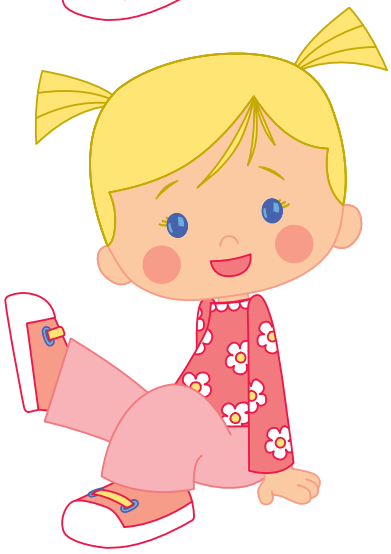

©2010 Mike Young Productions Ltd., KI.KA, ARD. All Rights Reserved.

ANSWER: 4

CHLOE'S closet

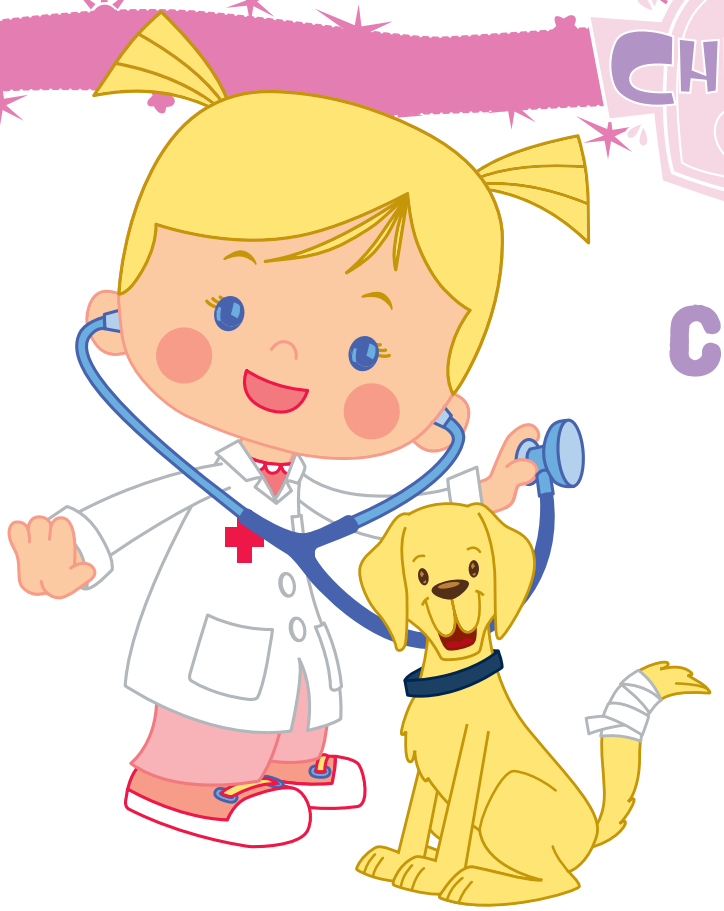

CIRCLE THE ITEMS BELOW THAT BELONG TO A VETERINARIAN?

1

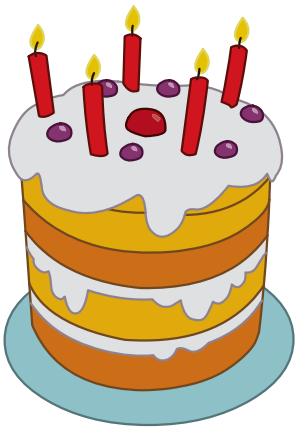

2

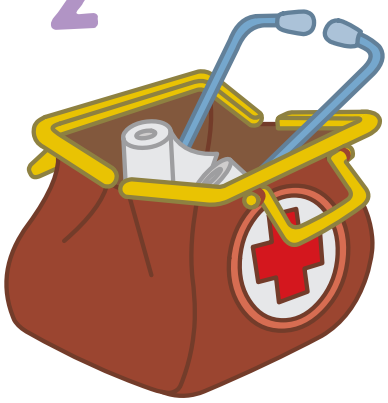

3

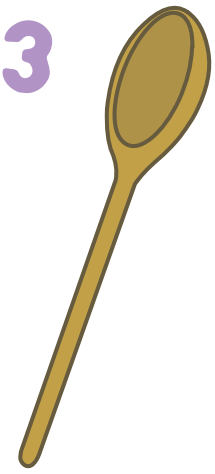

4

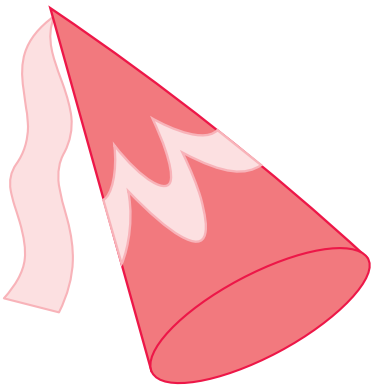

5

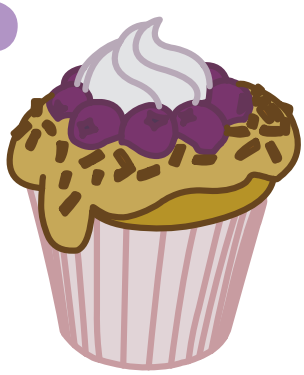

6

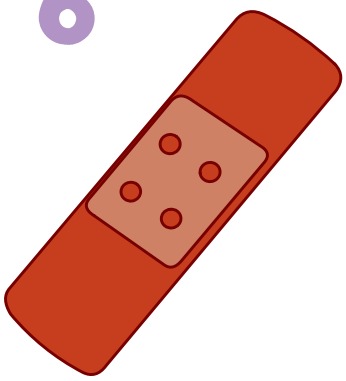

©2010 Mike Young Productions Ltd., KI.KA, ARD. All Rights Reserved.

ANSWER: 2, 6

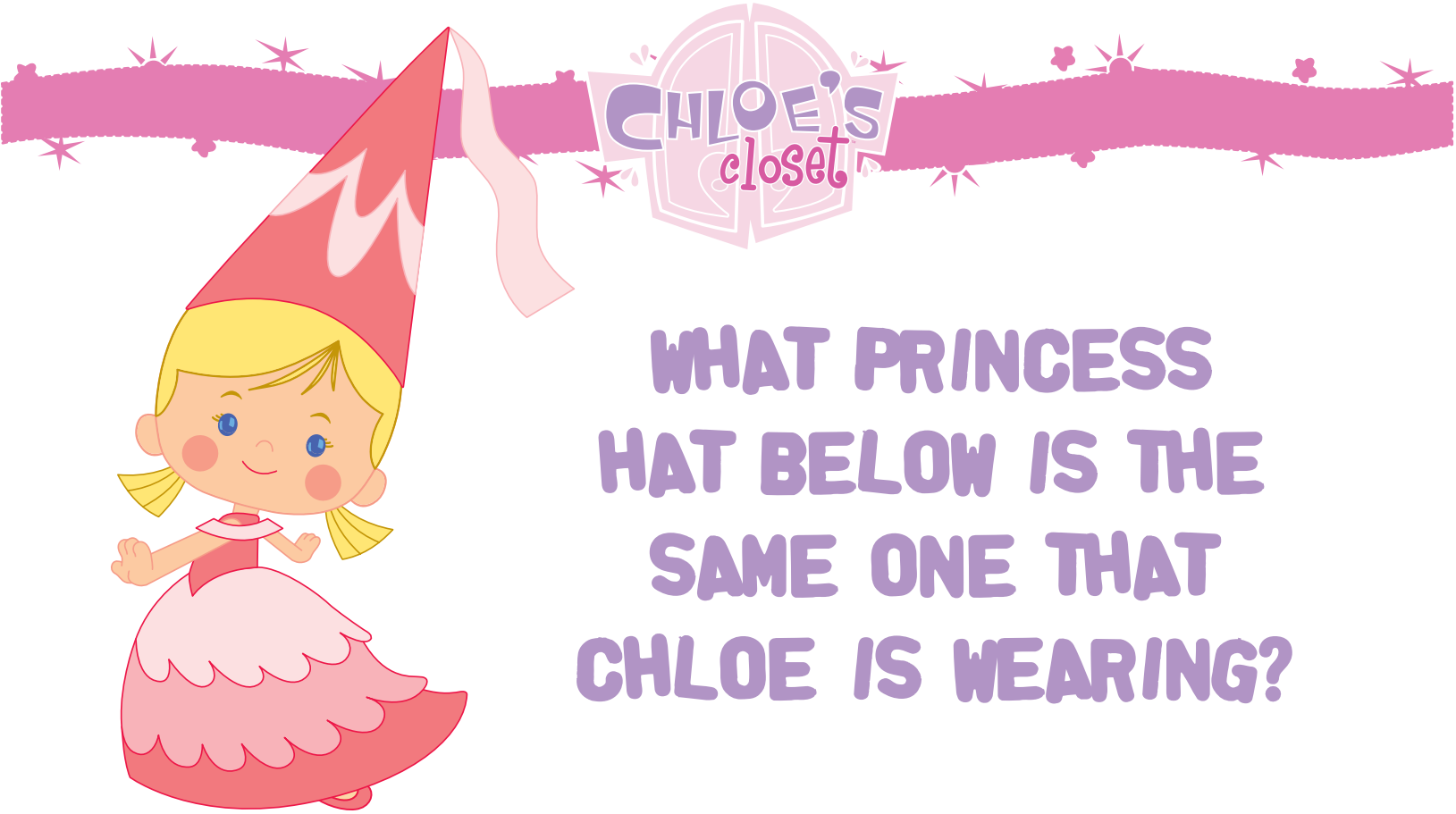

WHAT PRINCESS HAT BELOW IS THE SAME ONE THAT CHLOE IS WEARING?

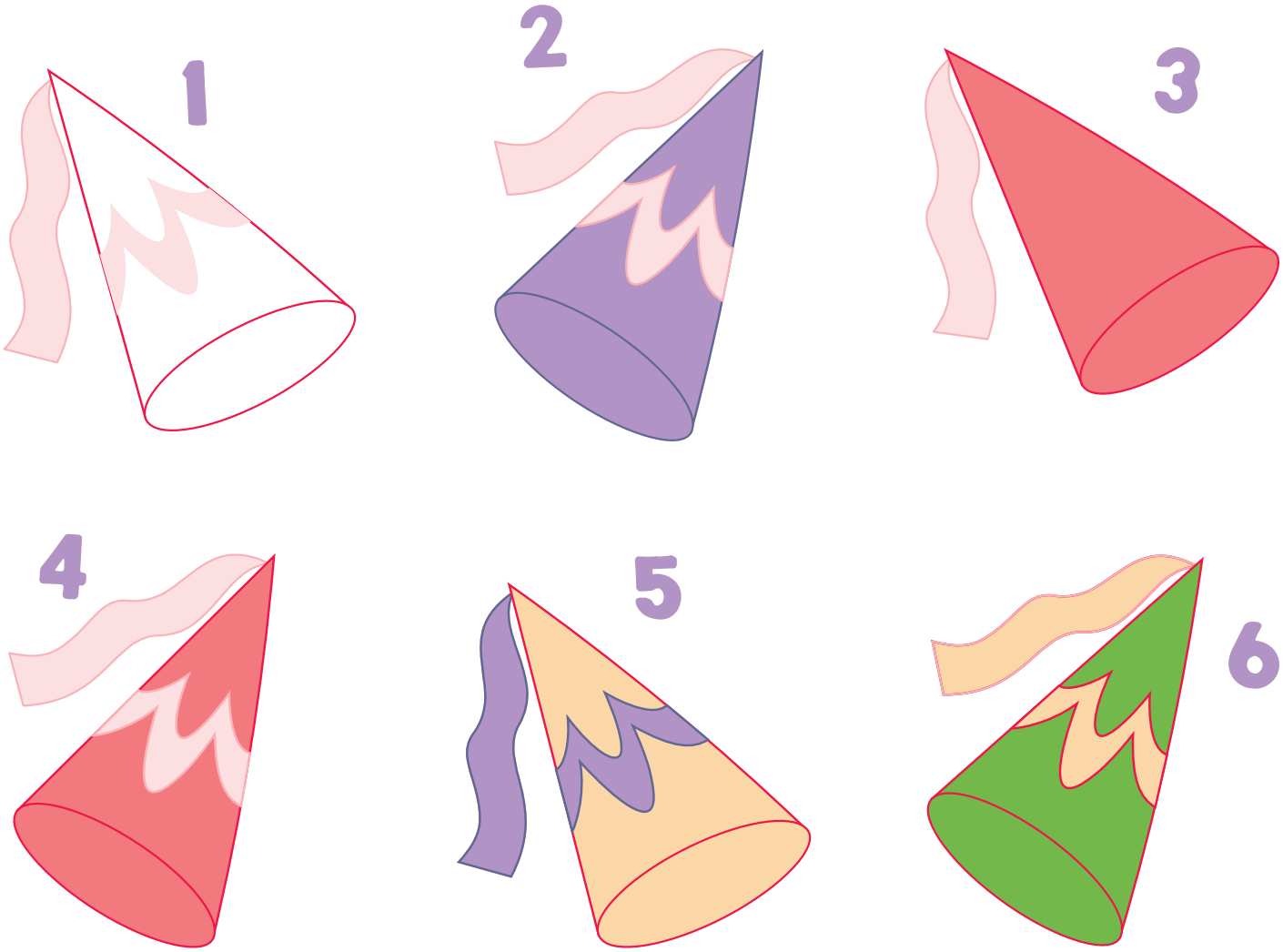

©2010 Mike Young Productions Ltd., KI.KA, ARD. All Rights Reserved.

ANSWER: 4